Theory Worksheet # 1 — Bass Clef

Fill in the note names.

1 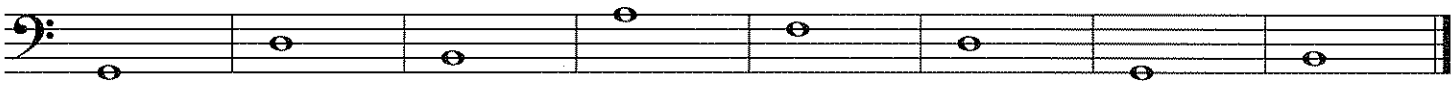

Fill in the note names.

2 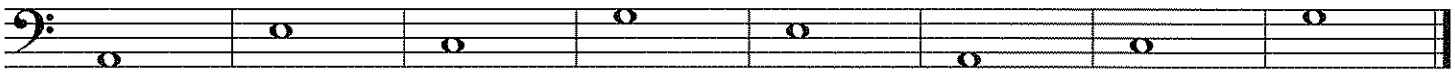

Fill in the note names.

3 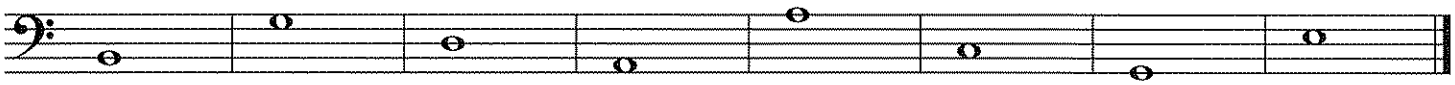

Fill in the note names.

4 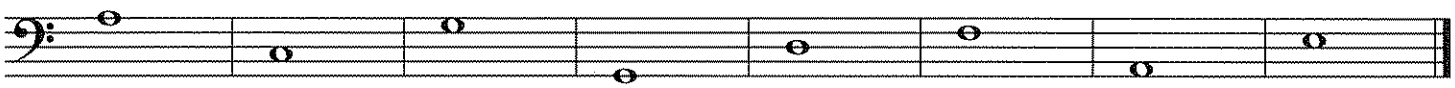

Write these notes using the lines only.

5 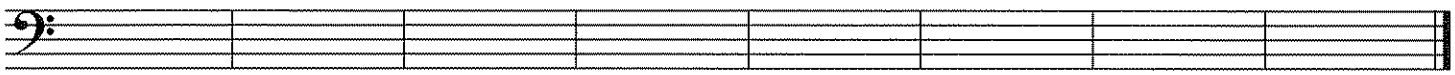

A B G D F B G D

Write these notes using the spaces only.

6 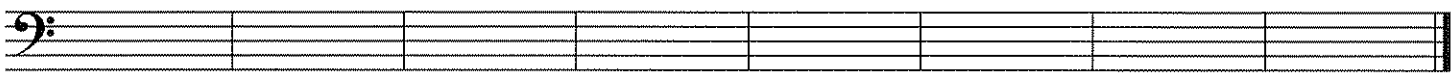

G A E C A C G E

Write these notes using lines and spaces.

7 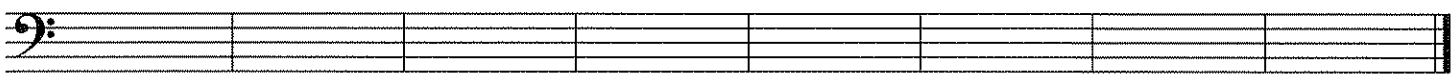

G E F D A C B D

Write these notes using lines and spaces.

8 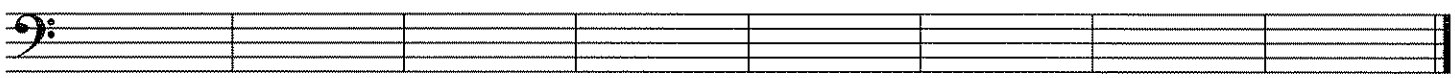

A F B E G C F D

Theory Worksheet # 1 — Treble Clef

Fill in the note names.

1 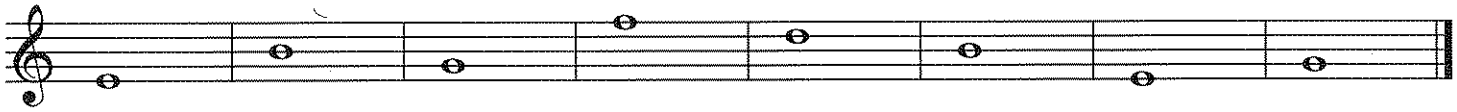

___ ___ ___ ___ ___ ___ ___ ___

Fill in the note names.

2 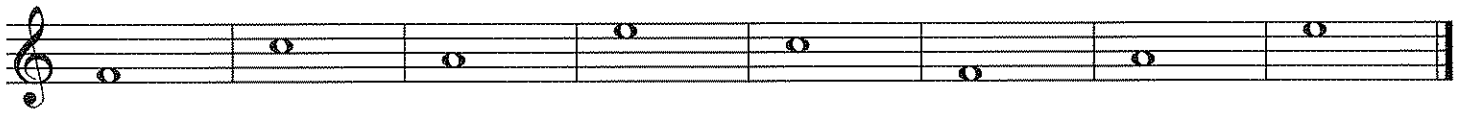

___ ___ ___ ___ ___ ___ ___ ___

Fill in the note names.

3 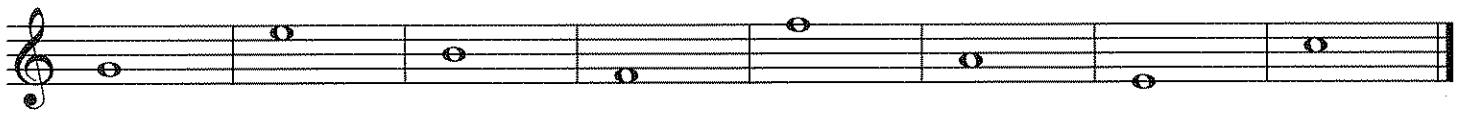

___ ___ ___ ___ ___ ___ ___ ___

Fill in the note names.

4 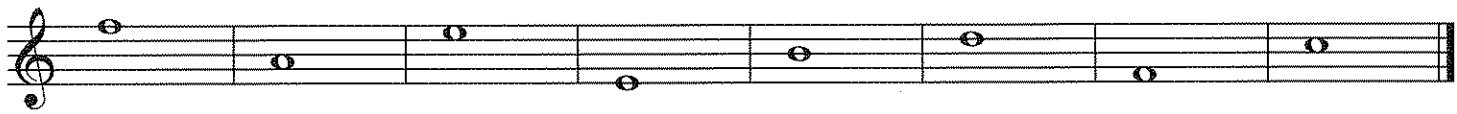

___ ___ ___ ___ ___ ___ ___ ___

Write these notes using the lines only.

5 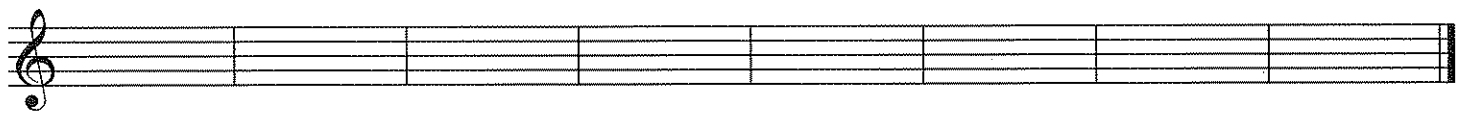

E B G D F B G D

Write these notes using the spaces only.

6 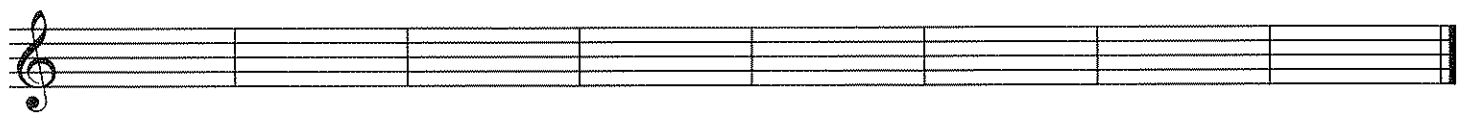

F A E C A C F E

Write these notes using lines and spaces.

7 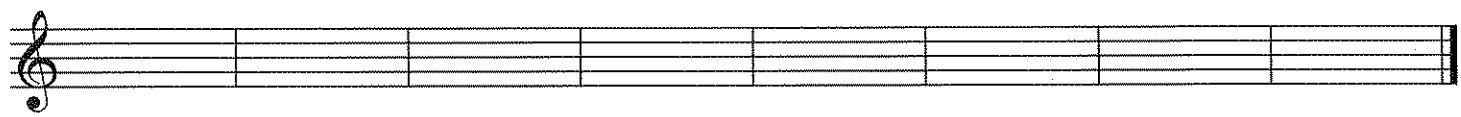

G E F D A C B D

Write these notes using lines and spaces.

8 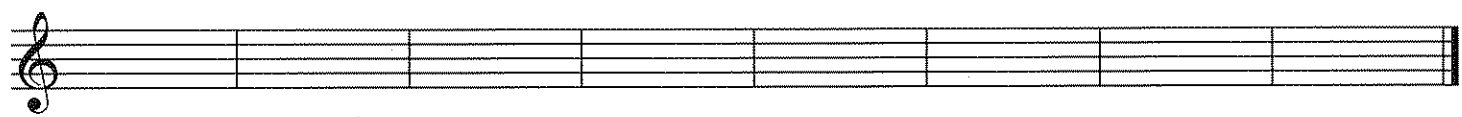

A F B E G C F D